How many foxes are in the toolbox?
One fox, two foxes, three foxes.
Are there three foxes in the toolbox?
No, there's more.
4, 5, 6, 7, 8, 9, 10, 11, 12, 13, 14, 15, 16 foxes.
Sixteen foxes are in the toolbox.

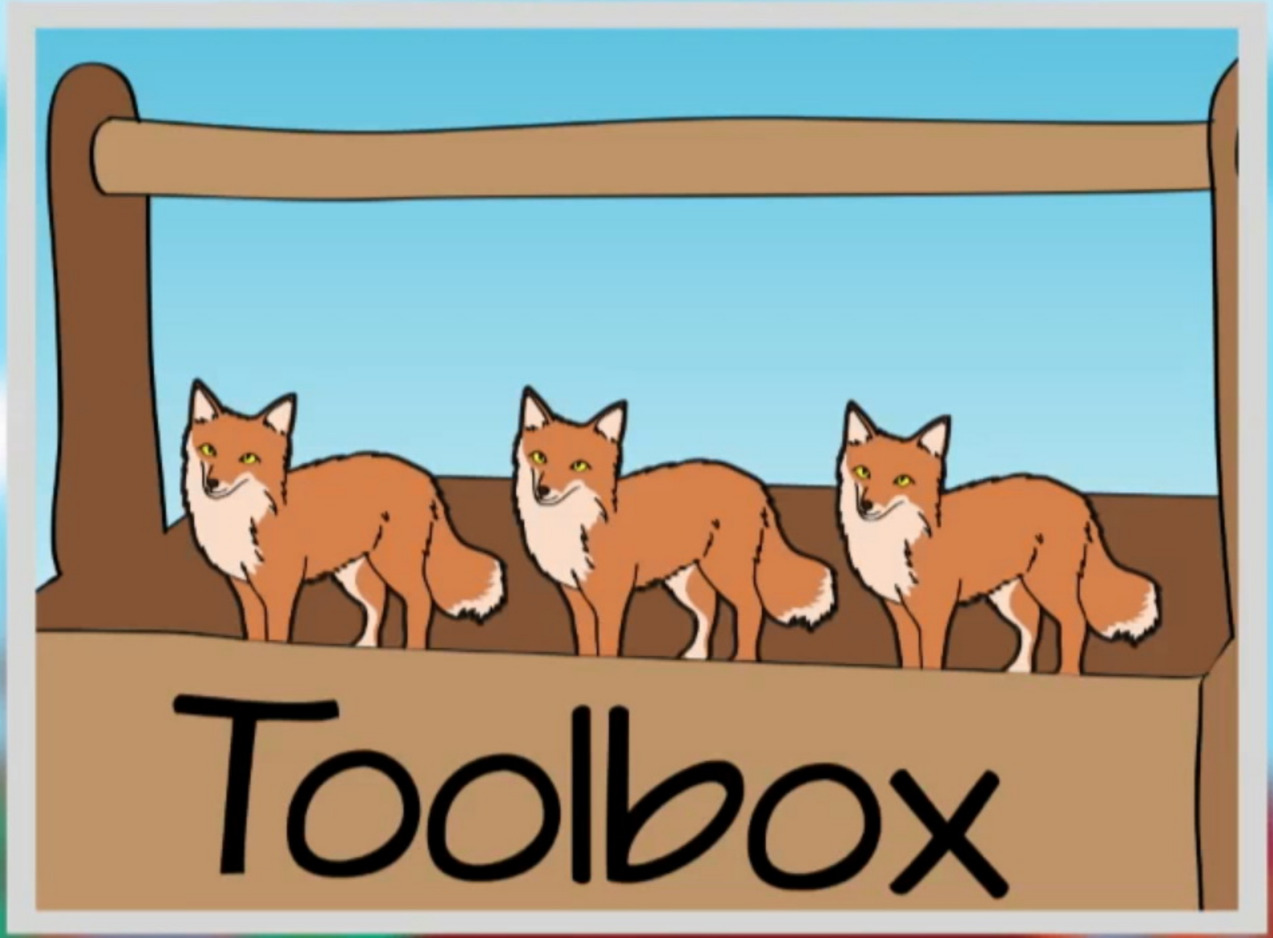

How many foxes are in the toolbox?

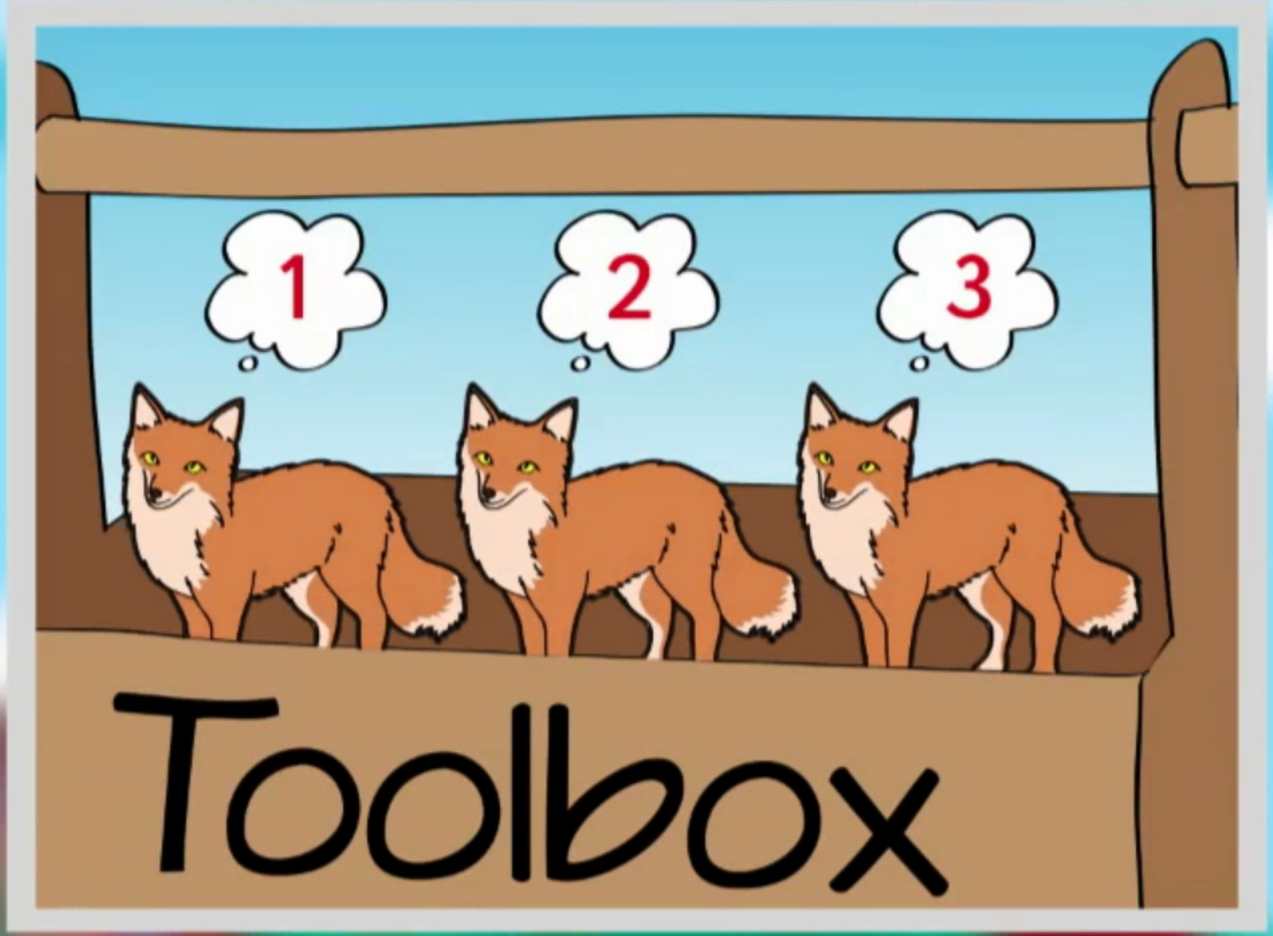

One fox, two foxes, three foxes.

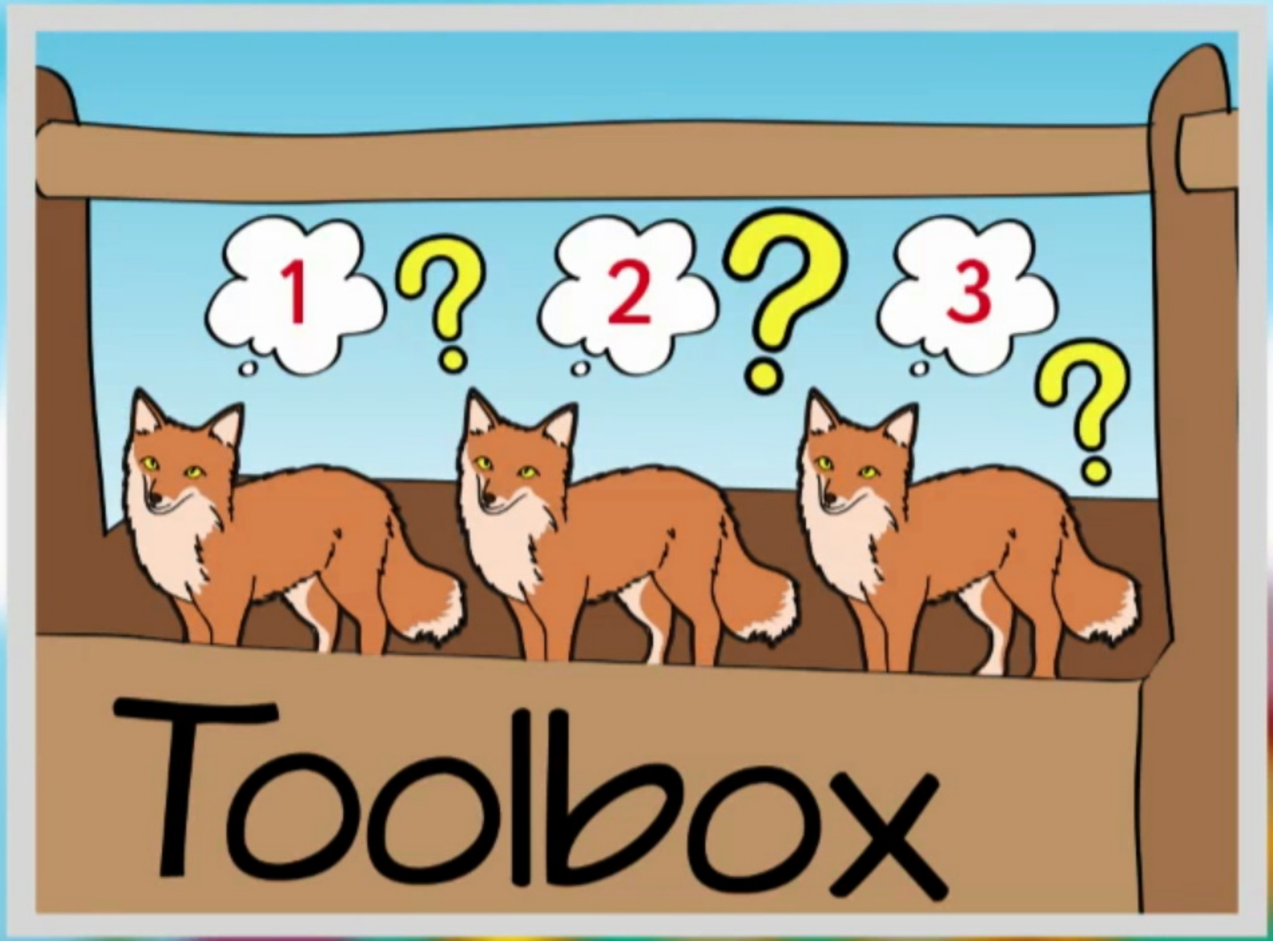

Are there three foxes in the toolbox?

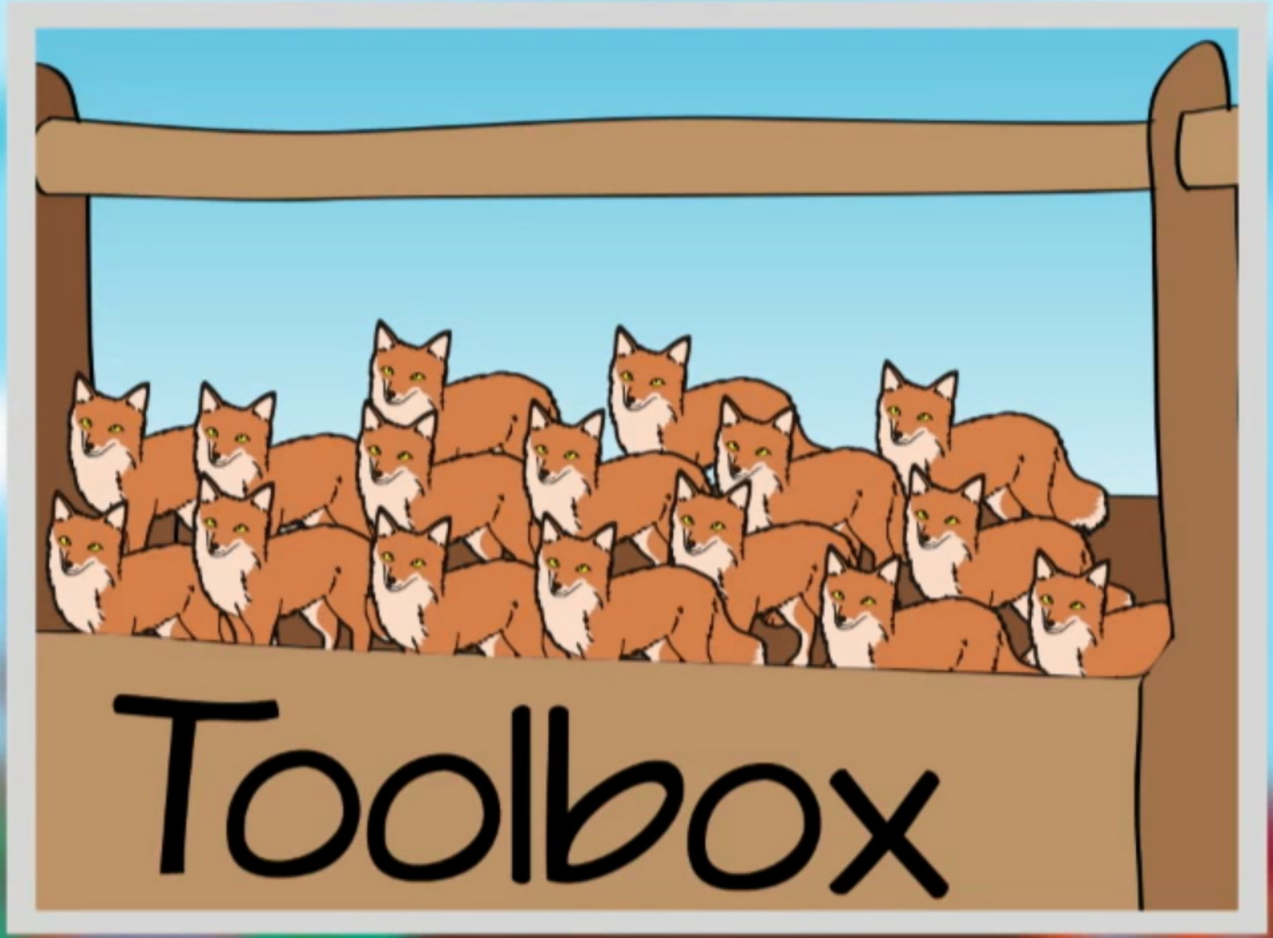

No, there's more.

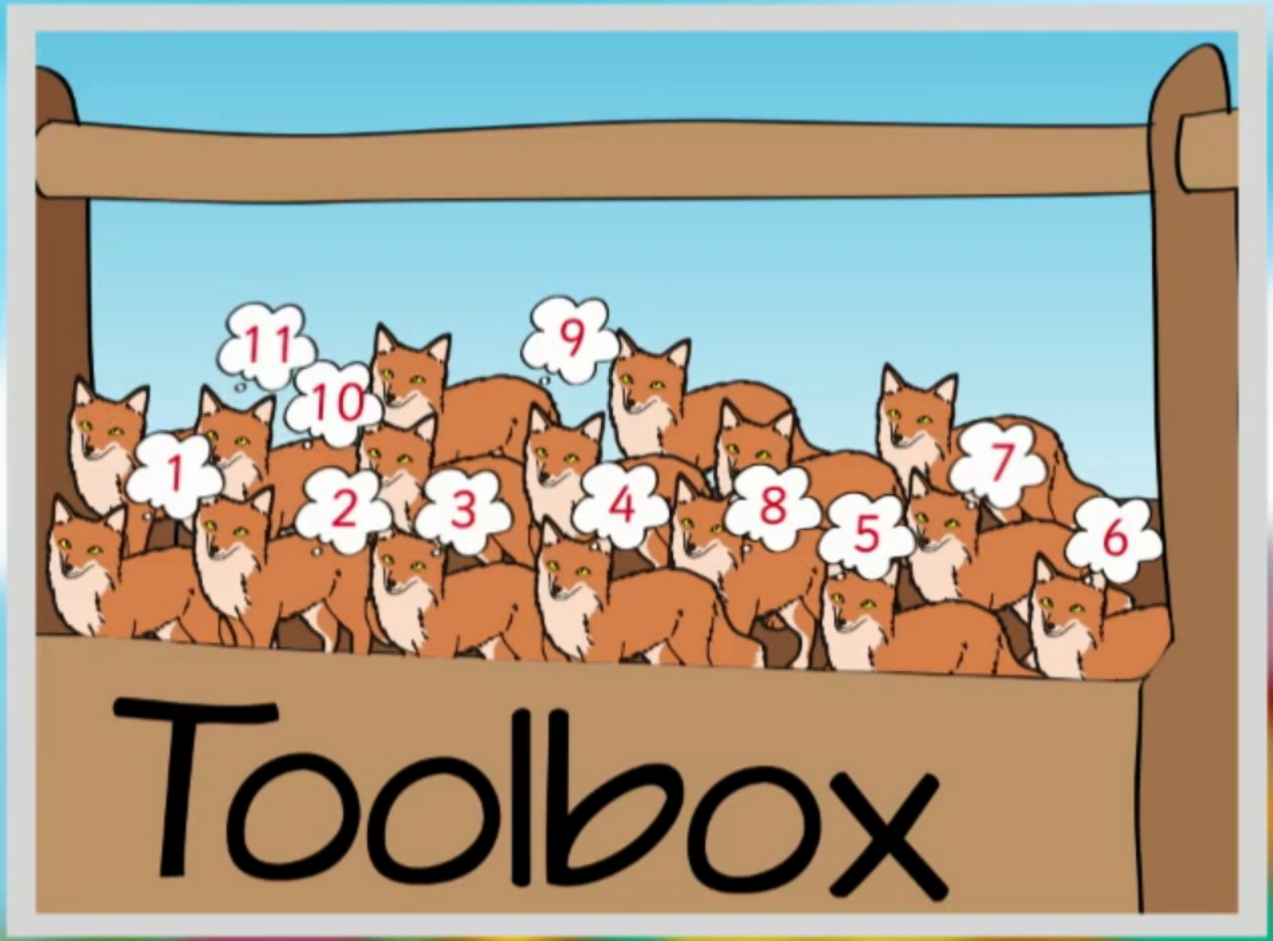

4, 5, 6, 7, 8, 9, 10, 11,

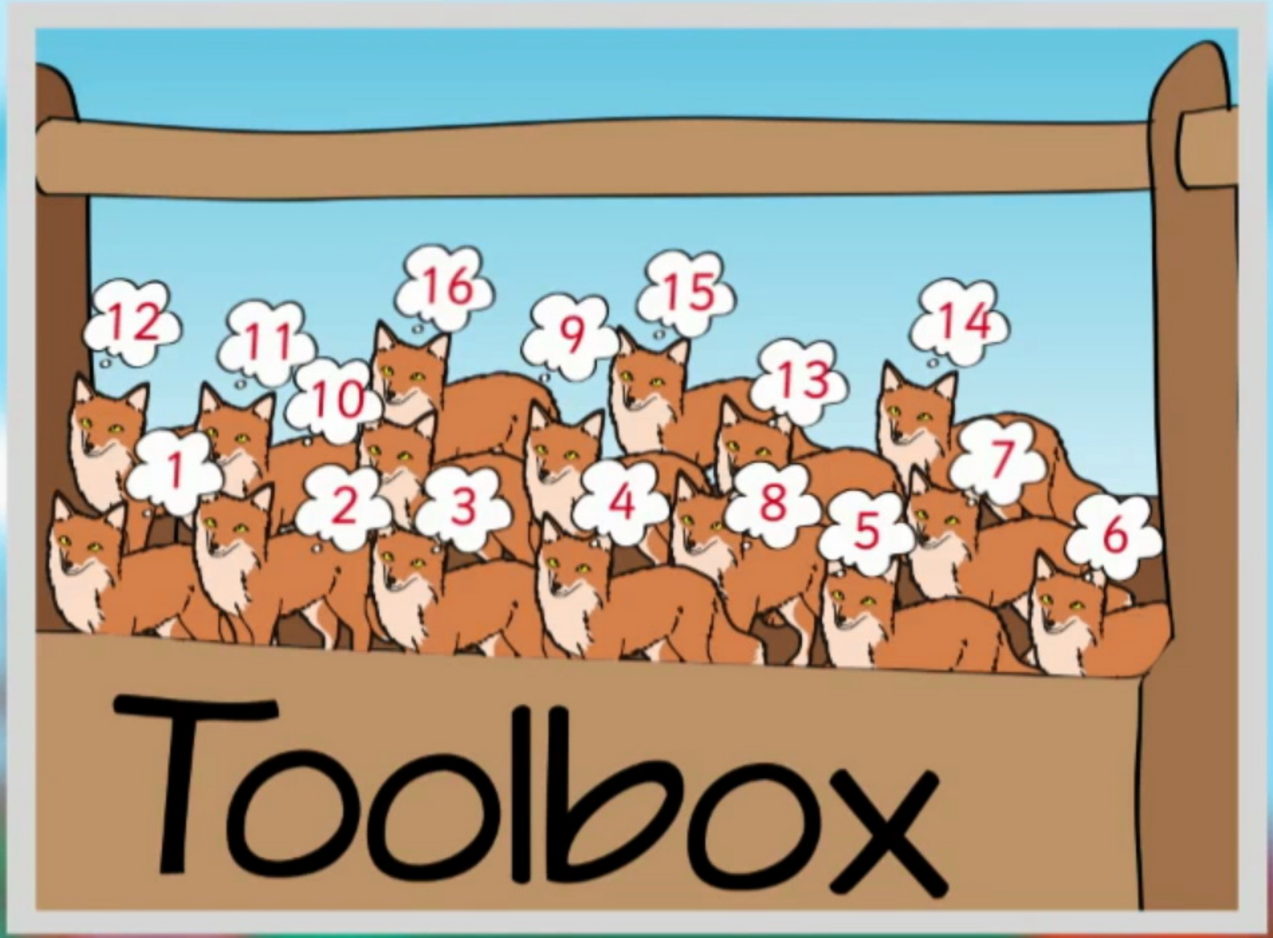

12, 13, 14, 15, 16 foxes.

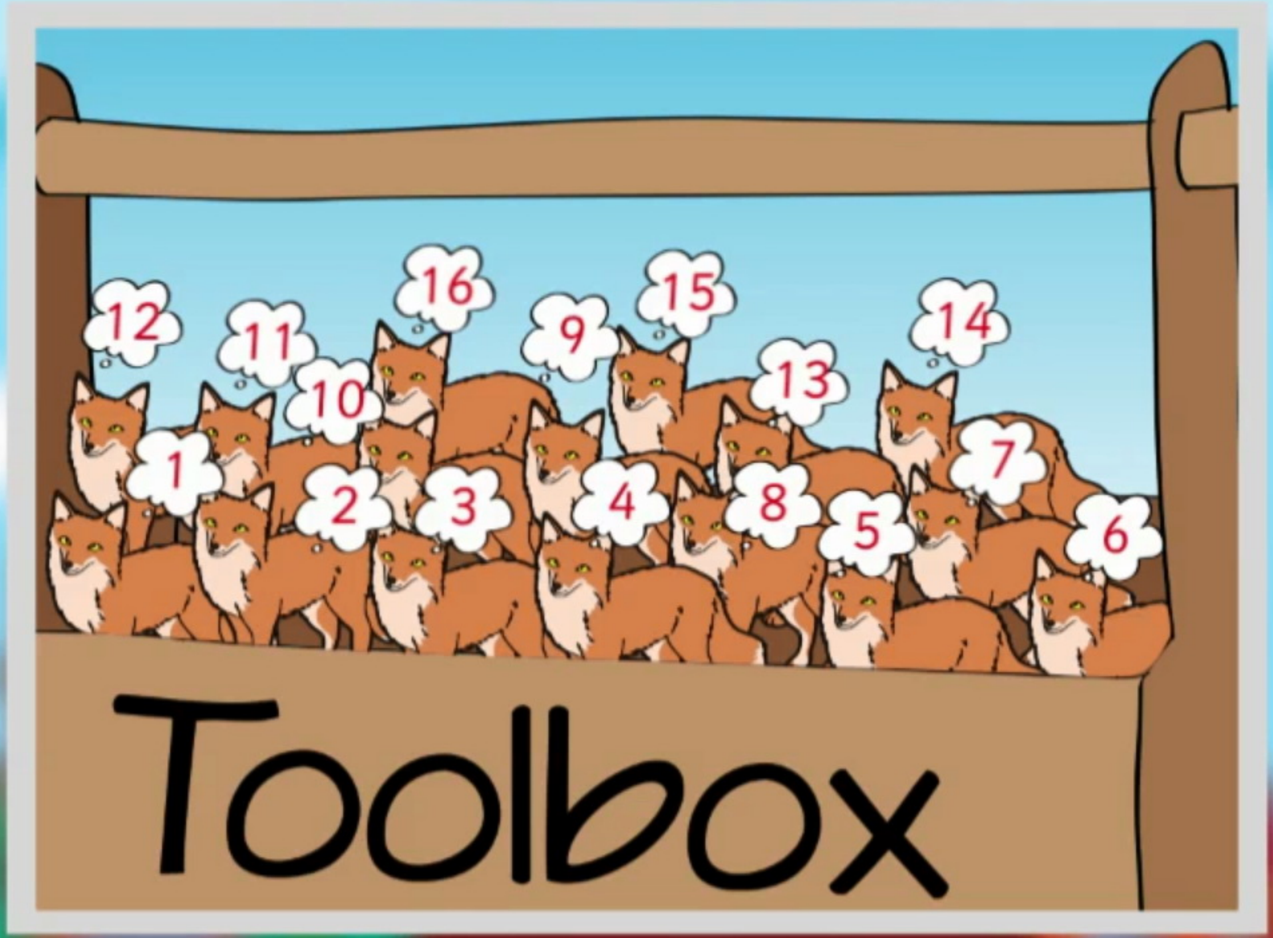

Sixteen foxes are in the toolbox.